SHARK TEETH COUNTING

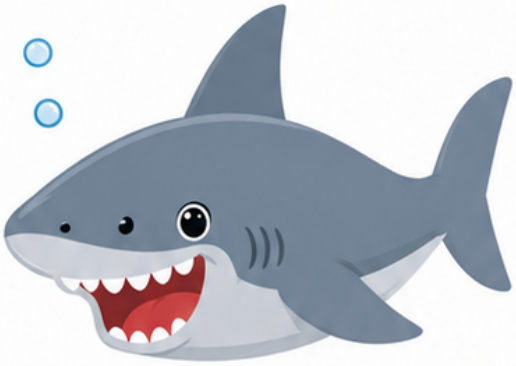

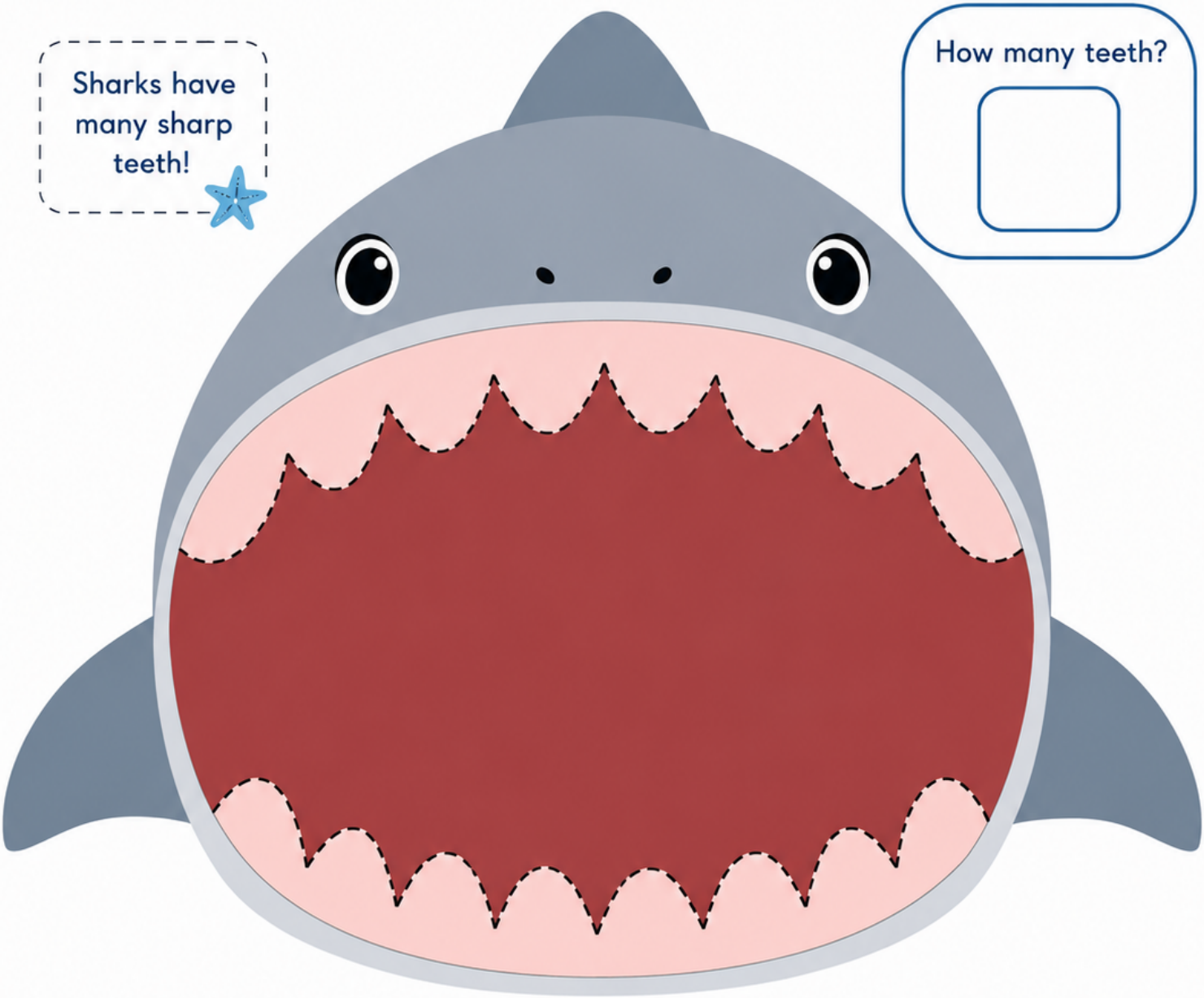

Count the teeth. Cut and paste the correct number of teeth in the shark's mouth.

Sharks have many sharp teeth!

How many teeth?

Preschool with Damla
PLAY • LEARN • GROW

SHARK TEETH

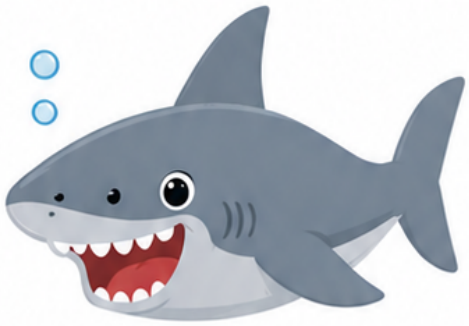

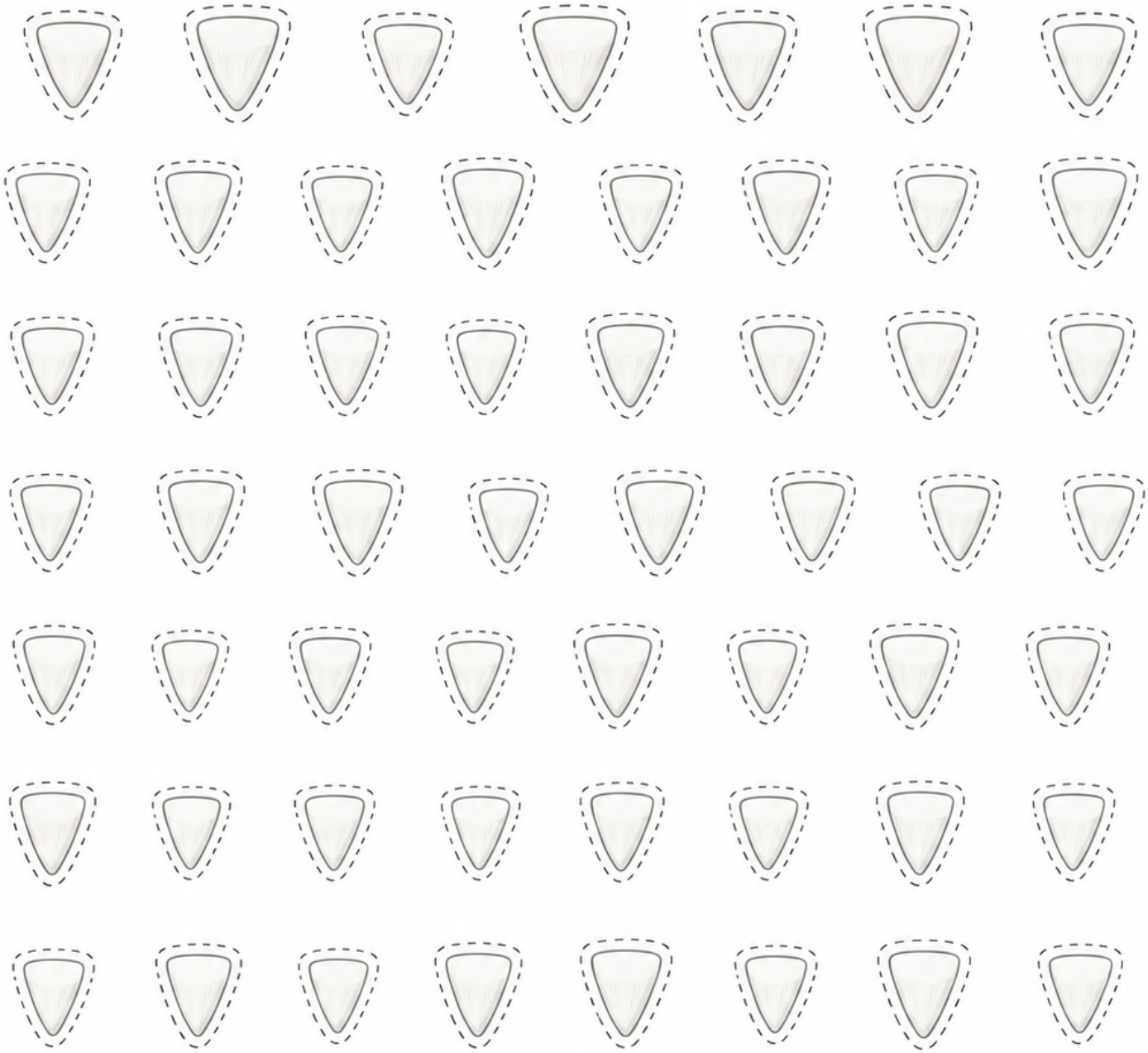

Cut out the shark teeth and use them to count in the shark's mouth!

Preschool with Damla
PLAY • LEARN • GROW